








How many are there ?







How many are there ?




8
10
12




9
8
6




9
5
6




4
7
11




How many are there ?



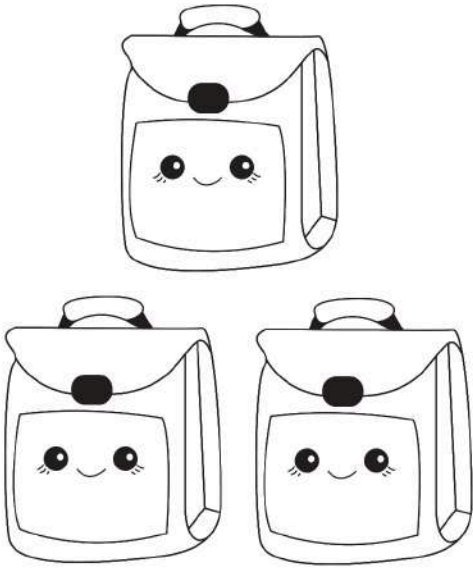
8
10
12



9
8
6



9
5
6



4
7
11