




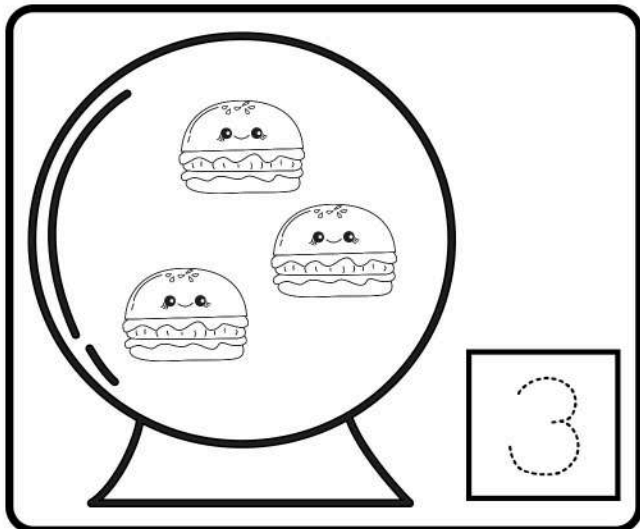


How many are there ?






How many are there ?

8  
10  
12

9  
8  
6

9  
5  
6

4  
7  
11



How many are there ?

